Counting Money

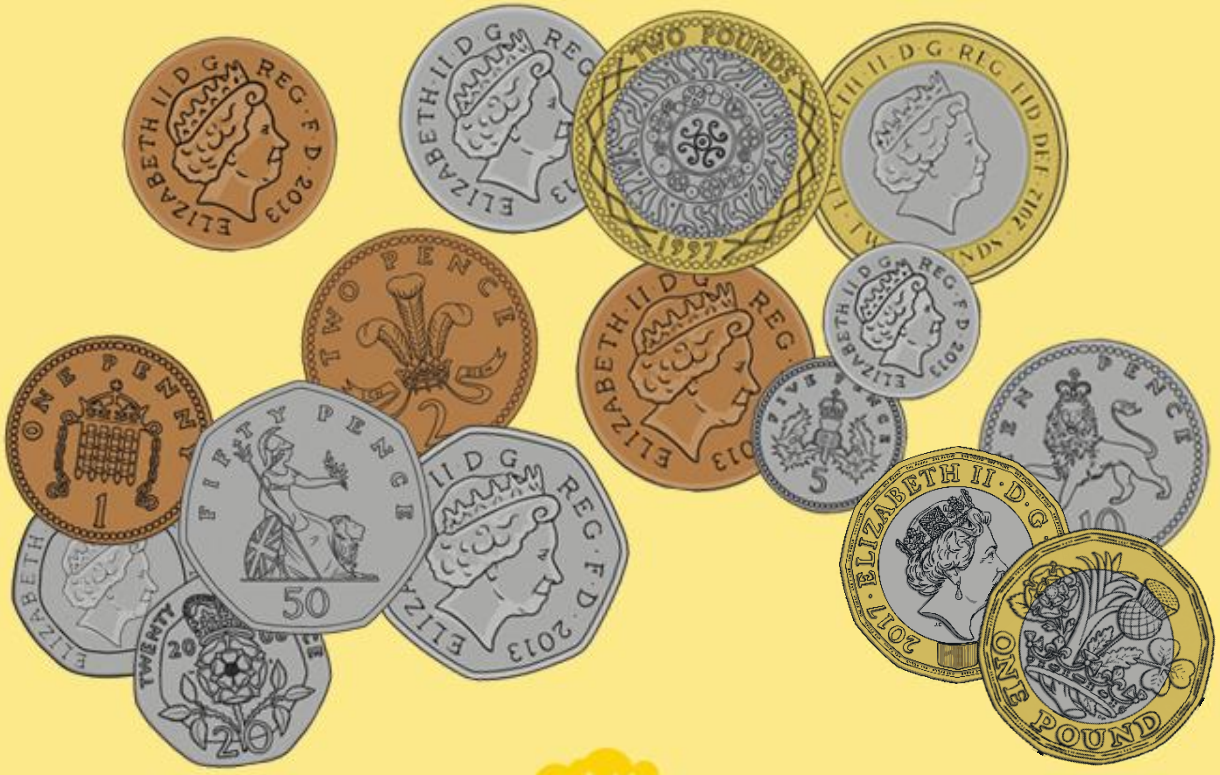

Counting Coins

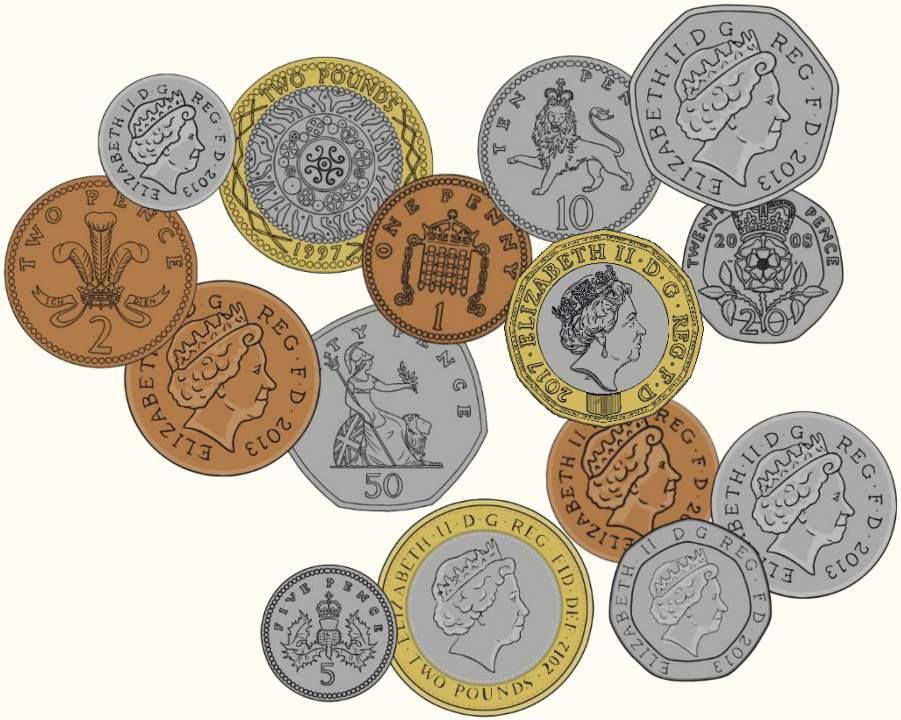

twinkl.co.uk

How Do We Count Coins?

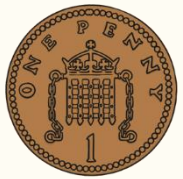	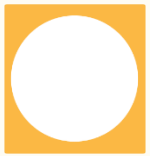	1p
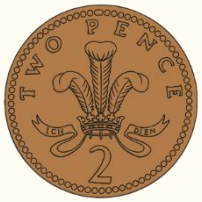	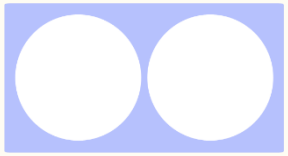	2p
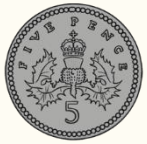	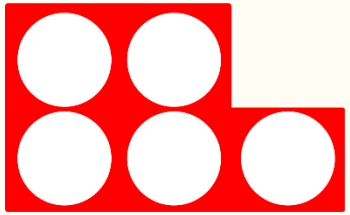	5p
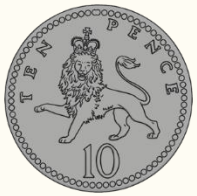	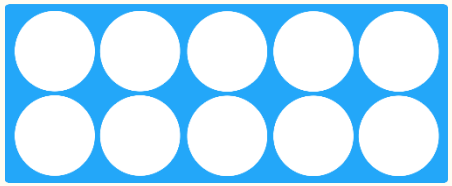	10p

twinkl.co.uk

How Do We Count Coins?

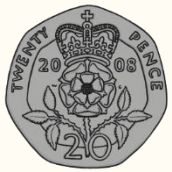	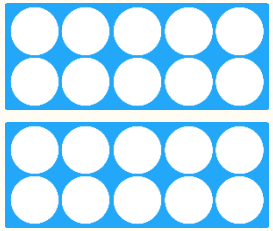	20p
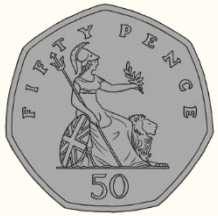	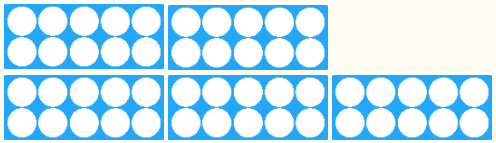	50p
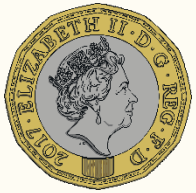	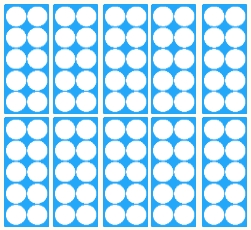	100p or £1
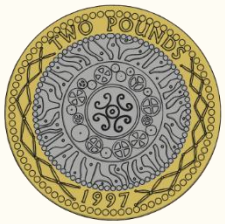	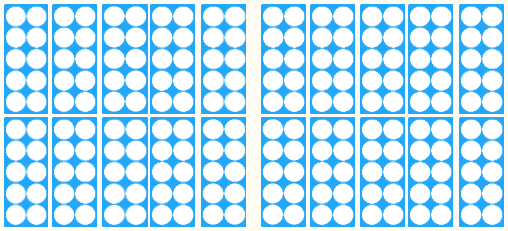	200p or £2

twinkl.co.uk

If you look carefully, each coin has a number on it which tells you what it is.

Some are different colours, shapes and sizes too.

What do you think is worth more? One penny or one pound?

twinkl.co.uk