Measure Perimeter of Simple 2D Shapes

Aim: I can measure the perimeter of simple 2D shapes.

The Perimeter of Triangles

Measure the perimeter of these triangles. Round the length of each side to the nearest centimetre when you measure it.

1.

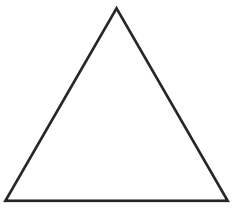

_____

2.

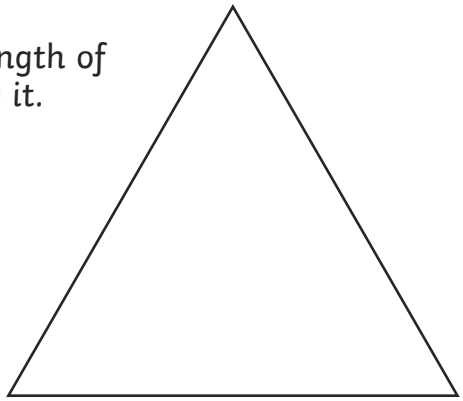

_____

3.

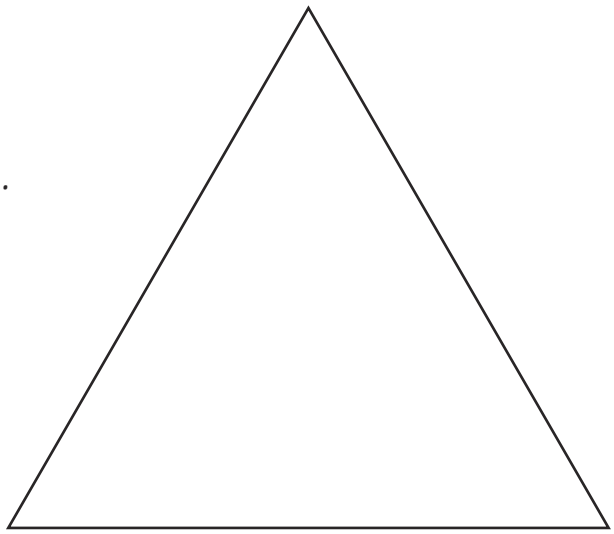

_____

4.

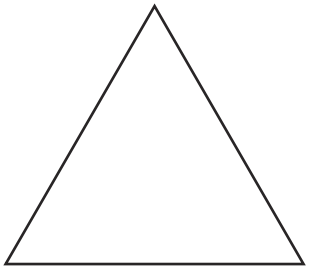

_____

5.

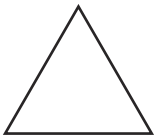

_____

6.

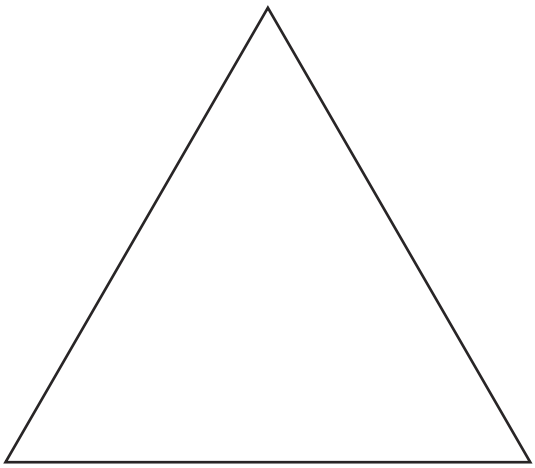

_____

The Perimeter of Rectangles

Measure the perimeter of these rectangles. Round the length of each side to the nearest centimetre when you measure it.

1.

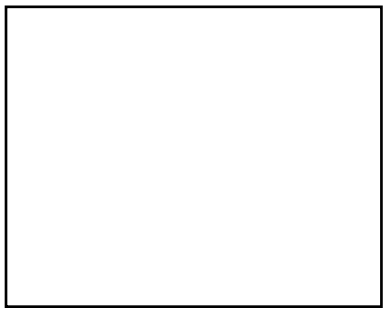

_____

2.

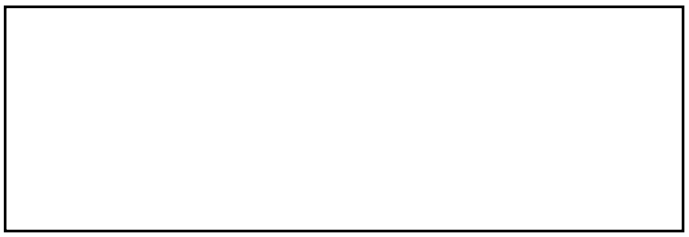

_____

3.

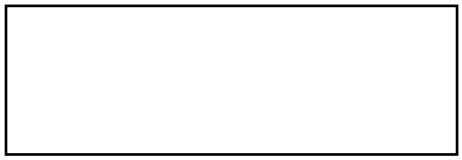

_____

4.

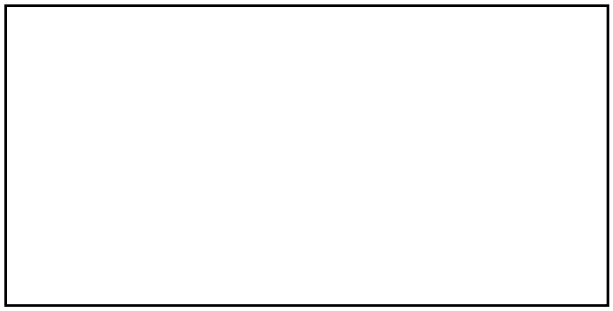

_____

5.

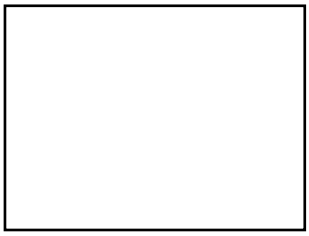

_____

6.

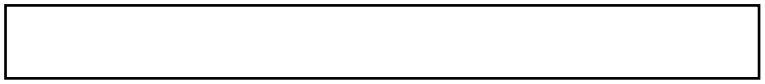

_____

7.

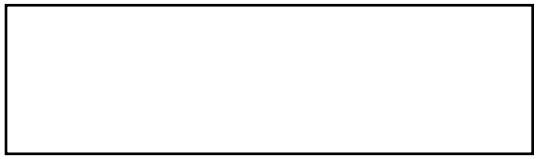

_____

8.

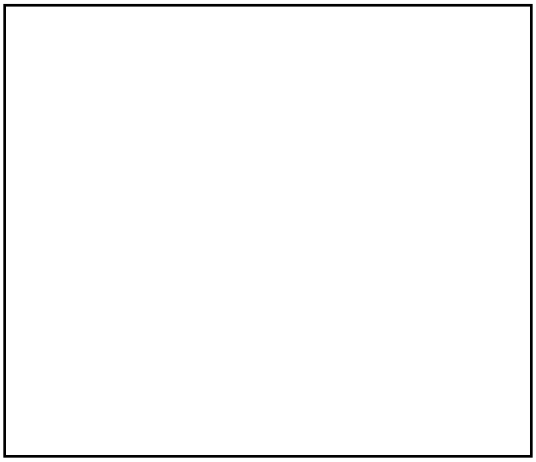

_____

The Perimeter of Polygons

Measure the perimeter of these polygons. Round the length of each side to the nearest centimetre when you measure it.

1.

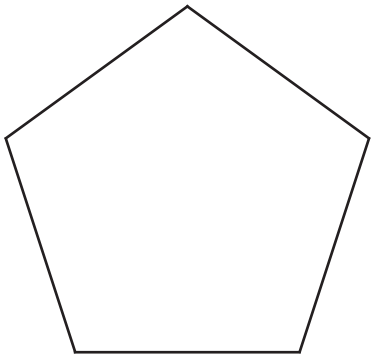

_____

2.

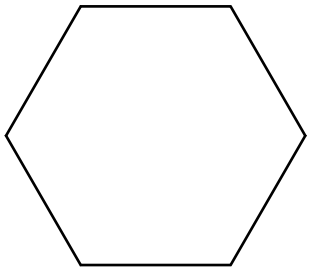

_____

3.

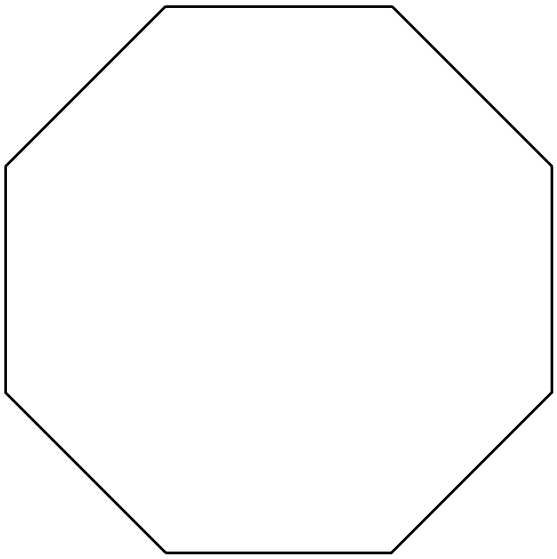

_____

4.

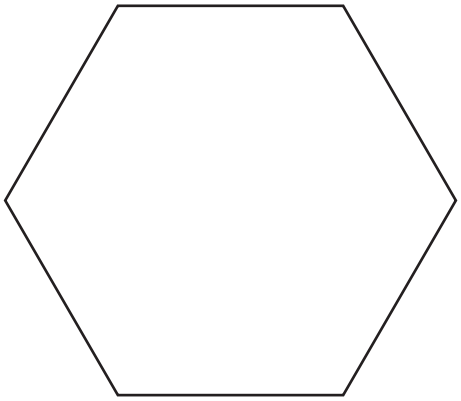

_____

5.

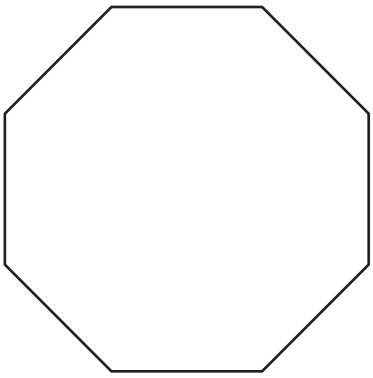

_____

6.

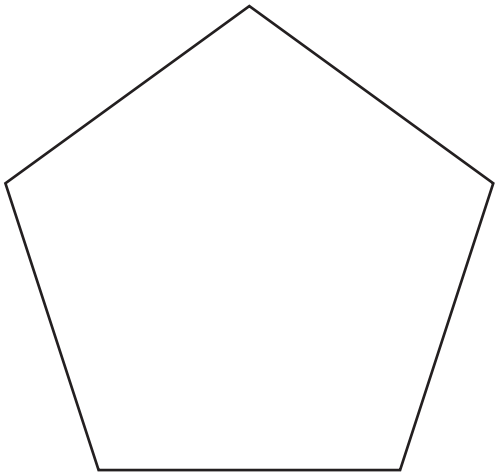

_____

Measure Perimeter of Simple 2D Shapes **Answers**

The Perimeter of Triangles

1. 9cm
2. 18cm
3. 24cm
4. 12cm
5. 6cm
6. 21cm
7. 13cm
8. 10cm
9. 13cm
10. 11cm

The Perimeter of Rectangles

1. 18cm
2. 24cm
3. 16cm
4. 24cm
5. 14cm
6. 22cm
7. 18cm
8. 26cm

The Perimeter of Polygons

1. 15cm
2. 12cm
3. 24cm
4. 18cm
5. 16cm
6. 20cm