Maths 3

1.

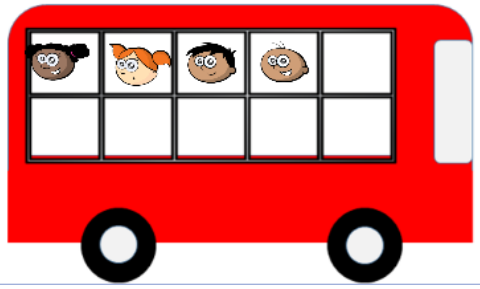

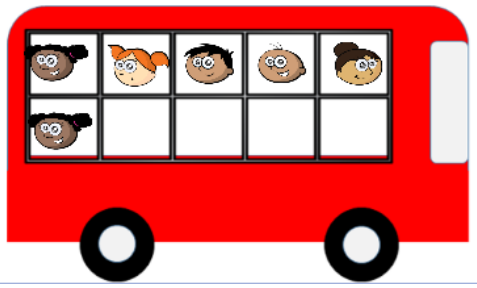

First, there were 4 children. Then 6 more came. How many are there now?

2.

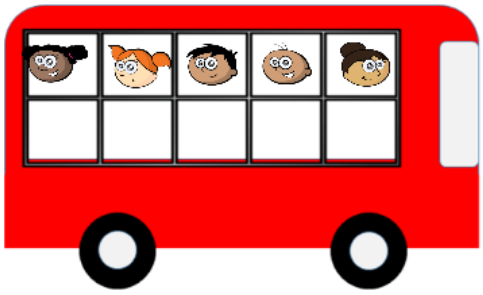

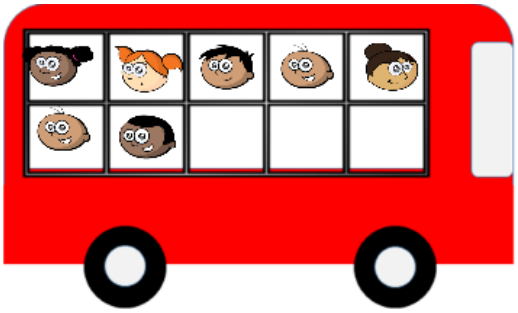

First, there were 5 children. Then 7 more came. How many children are there now?

3.

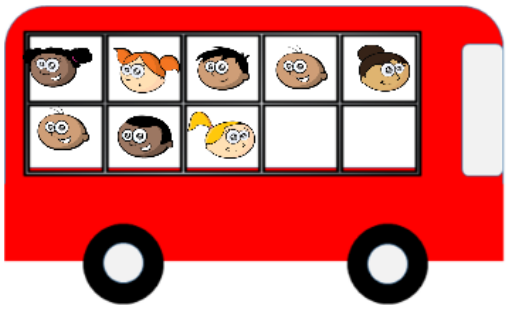

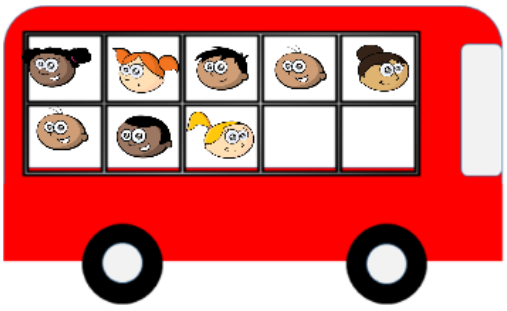

First, there were 8 children. Then 8 more came. How many children are there now?

4.

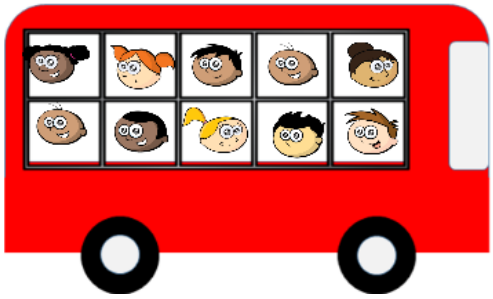

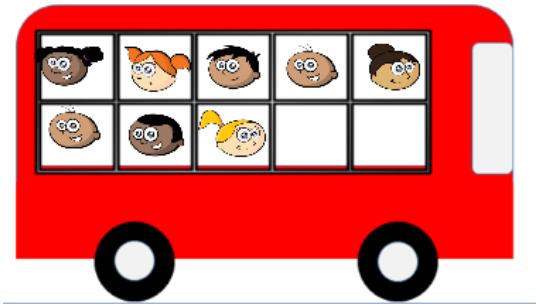

First, there were 10 children. Then 8 more came. How many children are there now?