Year 4

Decimals

Name _____

1

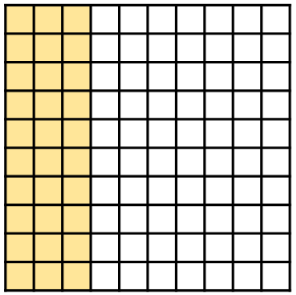

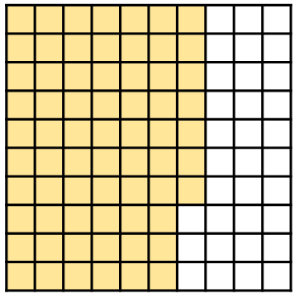

Each hundred grid represents one whole.
What fraction of each grid is shaded?

_____ _____

2 marks

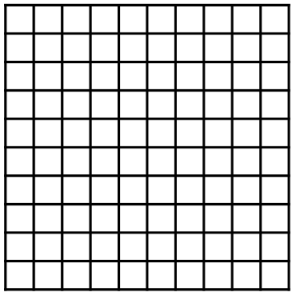

Shade 7 hundredths of this grid.

1 mark

2 Draw lines to match each place value grid to the correct number.

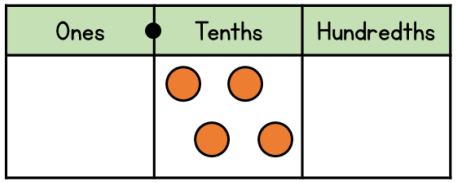

4

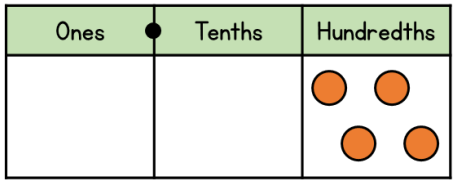

0.04

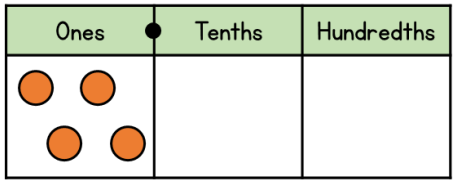

0.4

2 marks

3

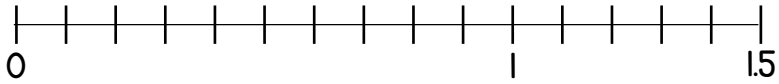

Draw lines to show where each number would go on the number line.

9 tenths $\frac{50}{100}$ 1.2

3 marks

4

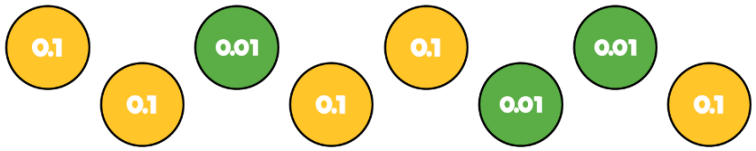

Teddy makes a number using counters.

Complete the sentences.

There are ____ tenths and ____ hundredths.

Teddy's number is _____

2 marks

5 Alex writes a number in a place value grid.

Ones	Tenths	Hundredths
5		

Alex divides her number by 10
Write down her answer in this place value grid.

Ones	Tenths	Hundredths

1 mark

6 Use this place value grid to show the answer to
39 ÷ 100

Tens	Ones	Tenths	Hundredths

1 mark

7 Fill in the missing numbers.

8 ÷ 100 = ☐

51 ÷ 10 = ☐

☐ ÷ 100 = 0.01

3 marks

Circle how confident you feel with decimals.

1	2	3	4	5
Not confident				Very confident