Name:

Maths Assessment Year 1: Geometry - Properties of Shapes

Objectives:

1. Recognise and name common 2D and 3D shapes, including: 2D shapes [for example, rectangles (including squares), circles and triangles].

2. Recognise and name common 3D shapes [for example, cuboids (including cubes), pyramids and spheres].

©twinkl.co.uk. You may photocopy this page.

1.

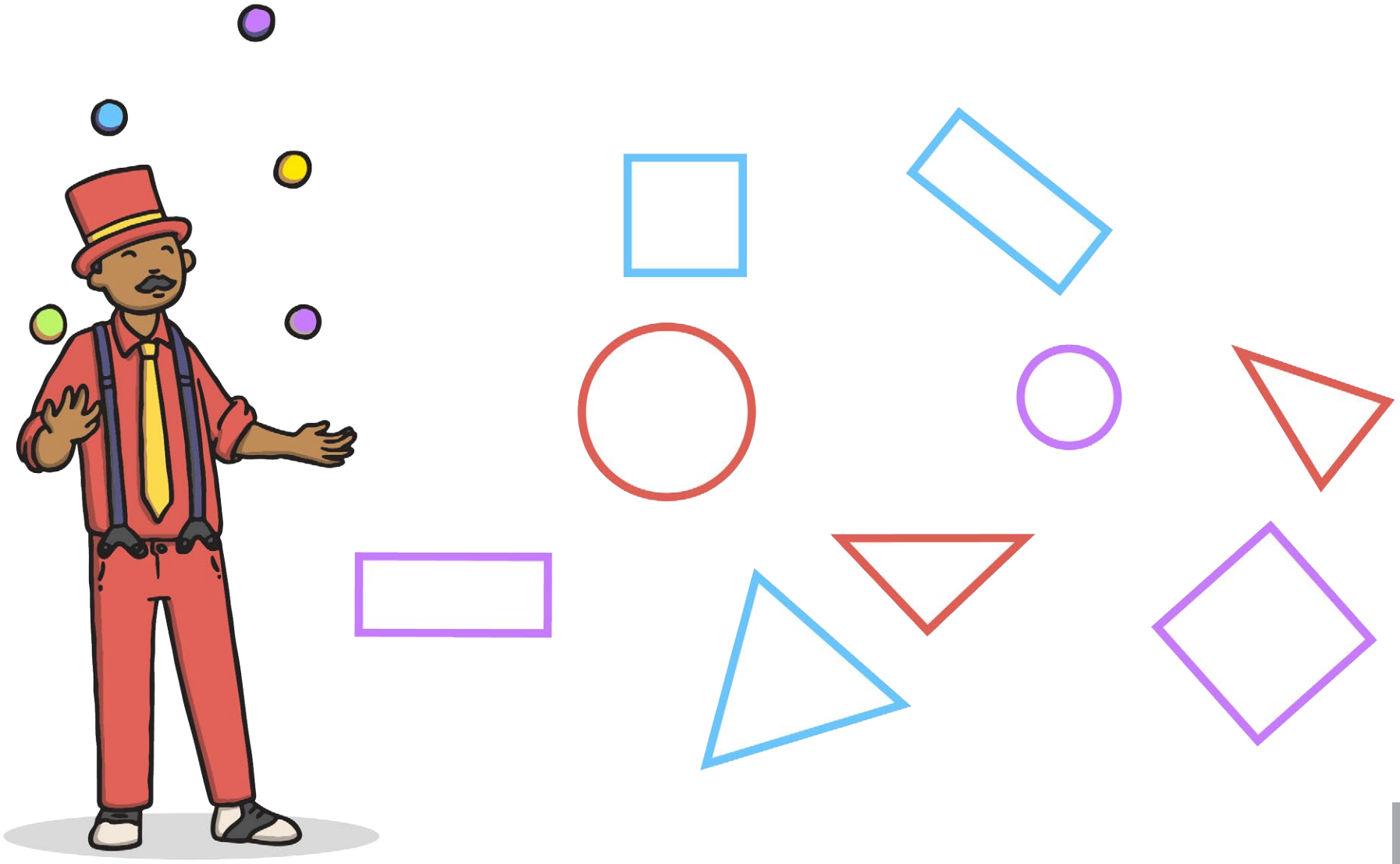

Total for this page

©twinkl.co.uk. You may photocopy this page.

2.

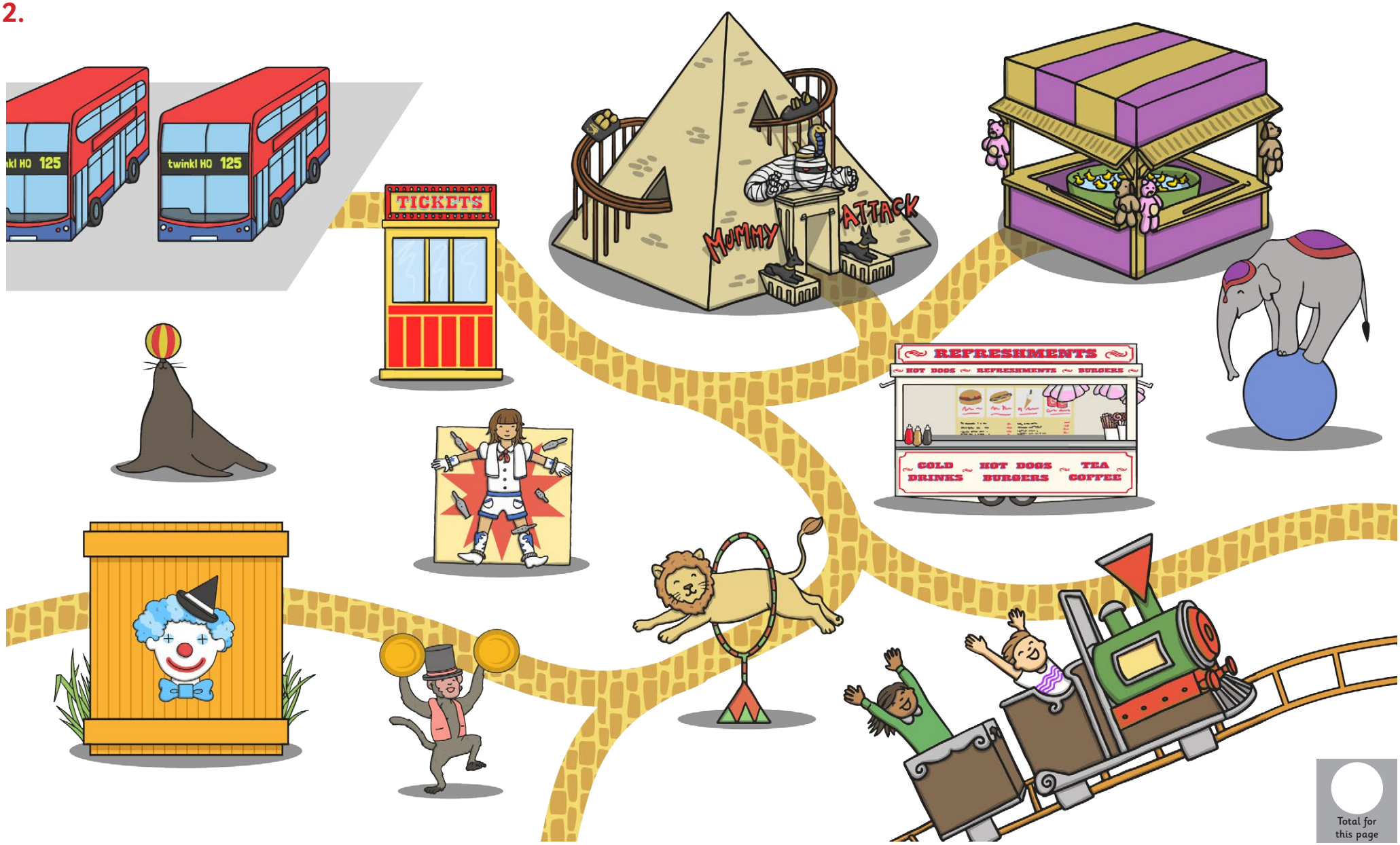

Total for this page

©twinkl.co.uk. You may photocopy this page.

3.

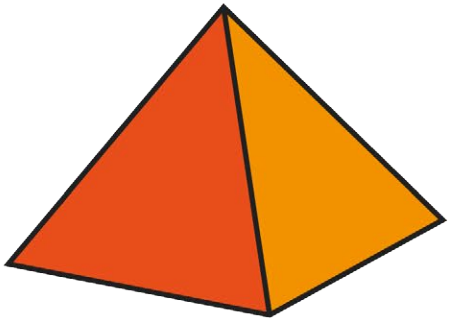

Sphere

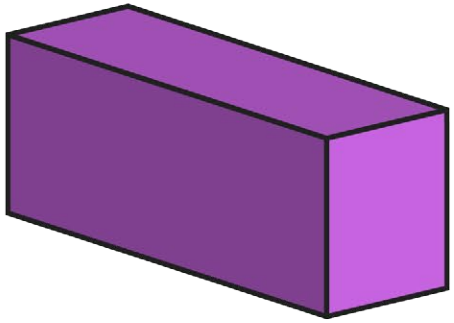

Pyramid

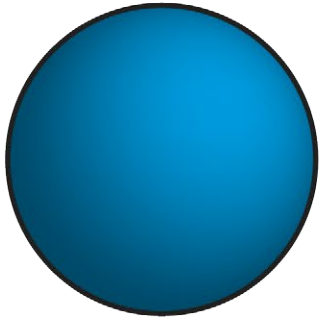

Cube

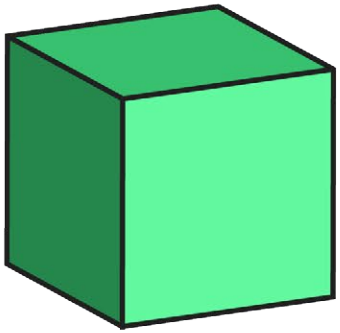

Cuboid

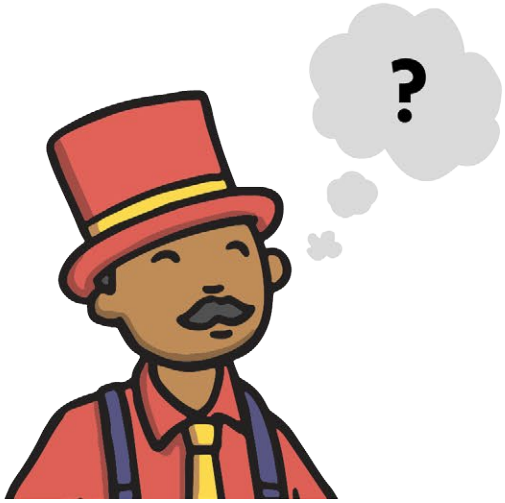

Total for this page

©twinkl.co.uk. You may photocopy this page.

Teacher Script and Answer Sheet: Maths Assessment Year 1:
Geometry - Properties of Shapes

question	instructions	marks	answers/notes
Children will need a red, blue, green and yellow pencil or felt tip pen.			
Recognise and name common 2D and 3D shapes, including: 2D shapes [for example, rectangles (including squares), circles and triangles].			
1	The juggler has dropped his bag of juggling balls and mixed them up. Can you help him sort them out? Colour all the triangles red Colour all the squares blue Colour all the rectangles green Colour all the circles yellow	4	One for triangles all correct One for squares all correct One for circles all correct One for rectangles all correct
Question 2a- 2g all relate to the fairground scene on the child's sheet			
2a	The monkey has hidden the juggler's shapes all over the fairground. Can you find 3 triangles and give them a red tick?	1	clown hat train funnel lions hoop also accept the triangular holes in the mummy ride
2b	Can you find 3 squares and give them a blue tick?	1	carriage on train ride knife throwing show knot on clowns bow tie
2c	Can you find 3 rectangles and give them a green tick?	1	crate ticket booth burger van
2d	Can you find 3 circles and give them a yellow tick?	1	seal's ball clown nose monkey symbals elephant ball also accept lions hoop
Recognise and name common 3D shapes [for example, cuboids (including cubes), pyramids and spheres].			
2e	Can you find a cuboid? Put a green circle round it.	1	The bus
2f	Can you find a pyramid? Put a red circle round it	1	The mummy ride
2g	Can you find a cube? Put a blue circle round it	1	The hook-a-duck
3	Can you help the juggler name these shapes? Draw a line from the shape to its name	1	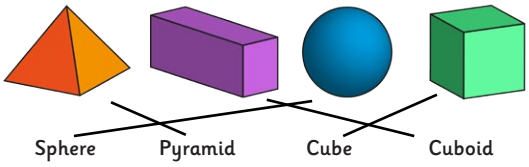
		Total 12	

©twinkl.co.uk. You may photocopy this page.